

1.

2.

3.

4.

CHAMPS 2022-23 ALL INDIA SCIENCE CHALLENGE EXAM (AIECE)

Instructions to the Candidate 1. Each question carries 1 mark. There is no negative marking. 2. Separate Optical Mark Reader (OMR) Answer Sheet is supplied to you along with question paper booklet. 3. Read the questions carefully and fill in the circle corresponding to your answer. Fill in the circle Complete 4. Rough work should be done only in the space provided in the Question Paper Booklet. 5. Return the OMR Answer sheet to the invigilator before leaving the examination hall. 6. You can carry the question paper with you after completing the examination. 7. Once you enter the examination hall, you are not permitted to leave till the end of the examination. IV Class Science A balanced diet is			:			·		
1. Each question carries 1 mark. There is no negative marking. 2. Separate Optical Mark Reader (OMR) Answer Sheet is supplied to you along with question paper booklet. 3. Read the questions carefully and fill in the circle corresponding to your answer. Fill in the circle Complete 4. Rough work should be done only in the space provided in the Question Paper Booklet. 5. Return the OMR Answer sheet to the invigilator before leaving the examination hall. 6. You can carry the question paper with you after completing the examination hall. 7. Once you enter the examination hall, you are not permitted to leave till the end of the examination. IV Class Science A balanced diet is		School	:			Date :	Time: 60 Min	•
A balanced diet is	 Each quest Separate C Read the q Rough wo Return the You can ca 	tion carries Optical Mar questions c rk should b OMR Ansv arry the que	s 1 mark. There is no k Reader (OMR) Ans arefully and fill in th be done only in the wer sheet to the inv estion paper with yo	o negative r swer Sheet ne circle co space prov igilator bef ou after cor	is supplied to your responding to your dided in the Quest fore leaving the e mpleting the exam	our answer. Fill in tion Paper Book xamination hall. mination.	n the circle Completely. let.	
(A) A diet that contains all the nutrients in the right amount. (B) A diet that contains only carbohydrates (C) A diet that contains vitamins and proteins (D) Both 'A' and 'C' Identify the mis-matched one. Microbes Diseases			<u>I</u>	V Clas	ss Scienc	<u>e</u>		
(B) A diet that contains only carbohydrates (C) A diet that contains vitamins and proteins (D) Both 'A' and 'C' Identify the mis-matched one. Microbes Diseases	A baland	ced die	t is					
(C) A diet that contains vitamins and proteins (D) Both 'A' and 'C' Identify the mis-matched one. Microbes Diseases	(A) A die	et that o	contains all t	he nuti	rients in the	e right amo	ount.	
(D) Both 'A' and 'C' Identify the mis-matched one. Microbes Diseases	(B) A die	et that	contains only	carbo	hydrates			
Identify the mis-matched one. Microbes Diseases	(C) A die	et that	contains vita	mins a	nd proteins			
Microbes (A) Virus Polio, Corona (B) Bacteria Common cold, Malaria (C) Fungi Ringworm, Athlete's foot (D) Protozoa Dysentery, Food poisoning Fathima is a 10 year old girl. How many teeth is she likely to have? (A) 14 (B) 28 (C) 32 (D) 20 Anita says "Carbohydrates give us energy" Sima says "Proteins are not the growth of our body" Nirmala says "Fats protect us from diseases". Who among the three is the incorrect statement? (A) Anita and Sima (B) Nirmala and sima	(D) Both	ı 'A' and	d 'C'					
(A) Virus Polio, Corona (B) Bacteria Common cold, Malaria (C) Fungi Ringworm, Athlete's foot (D) Protozoa Dysentery, Food poisoning Fathima is a 10 year old girl. How many teeth is she likely to have? (A) 14 (B) 28 (C) 32 (D) 20 Anita says "Carbohydrates give us energy" Sima says "Proteins are not the growth of our body" Nirmala says "Fats protect us from diseases". Who among the three is the incorrect statement? (A) Anita and Sima (B)Nirmala and sima	Identify	the mi	s-matched or	ne.				
(B) Bacteria Common cold, Malaria (C) Fungi Ringworm, Athlete's foot (D) Protozoa Dysentery, Food poisoning Fathima is a 10 year old girl. How many teeth is she likely to have? (A) 14 (B) 28 (C) 32 (D) 20 Anita says "Carbohydrates give us energy" Sima says "Proteins are not the growth of our body" Nirmala says "Fats protect us from diseases". Who among the three is the incorrect statement? (A) Anita and Sima (B)Nirmala and sima		Microb	es		Diseases			
(C) Fungi Ringworm, Athlete's foot (D) Protozoa Dysentery, Food poisoning Fathima is a 10 year old girl. How many teeth is she likely to have? (A) 14 (B) 28 (C) 32 (D) 20 Anita says "Carbohydrates give us energy" Sima says "Proteins are not the growth of our body" Nirmala says "Fats protect us from diseases". Who among the three is the incorrect statement? (A) Anita and Sima (B)Nirmala and sima	(A)	Virus			Polio, Coro	na		
(D) Protozoa Dysentery, Food poisoning Fathima is a 10 year old girl. How many teeth is she likely to have? (A) 14 (B) 28 (C) 32 (D) 20 Anita says "Carbohydrates give us energy" Sima says "Proteins are not the growth of our body" Nirmala says "Fats protect us from diseases". Who among the three is the incorrect statement? (A) Anita and Sima (B)Nirmala and sima	(B)	Bacteri	a		Common c	old, Malar	ia	
Fathima is a 10 year old girl. How many teeth is she likely to have? (A) 14 (B) 28 (C) 32 (D) 20 Anita says "Carbohydrates give us energy" Sima says "Proteins are not the growth of our body" Nirmala says "Fats protect us from diseases". Who among the three is the incorrect statement? (A) Anita and Sima (B) Nirmala and sima	(C)	Fungi			Ringworm,	Athlete's	foot	
(A) 14 (B) 28 (C) 32 (D) 20 Anita says "Carbohydrates give us energy" Sima says "Proteins are not the growth of our body" Nirmala says "Fats protect us from diseases". Who among the three is the incorrect statement? (A) Anita and Sima (B)Nirmala and sima	(D)	Protozo	a		Dysentery,	Food pois	oning	1
Anita says "Carbohydrates give us energy" Sima says "Proteins are not the growth of our body" Nirmala says "Fats protect us from diseases". Who among the three is the incorrect statement? (A) Anita and Sima (B)Nirmala and sima	Fathima	a is a 10) year old gir	1. How	many teeth	is she like	ely to have?	1
the growth of our body" Nirmala says "Fats protect us from diseases". Who among the three is the incorrect statement? (A) Anita and Sima (B)Nirmala and sima	(A) 14		(B) 28		(C) 32	(D) 20	
Nirmala says "Fats protect us from diseases". Who among the three is the incorrect statement? (A) Anita and Sima (B)Nirmala and sima	Anita sa	ys "Ca	rbohydrates ;	give us	energy" Si	ma says "F	Proteins are need	led fo
the incorrect statement? (A) Anita and Sima (B)Nirmala and sima	the grow	vth of o	ur body"					
(A) Anita and Sima (B)Nirmala and sima	Nirmala	says "l	Fats protect 1	us from	diseases".	Who amor	ng the three is gi	iving
	the inco	rrect st	tatement?					
(0) 4 1: 4 27: 4	(A) Anita	a and S	ima		(B)Nirma	la and sim	ıa	
(C) Anita and Nirmala (D) Only Nirmala	(C) Anita	a and N	Iirmala		(D) Only	Nirmala		

- 5. A group of four people made the following statements on water cycle.
 - (I) Water gets heated and evaporates
 - (II) Clouds are made up of water vapour
 - (III) Plants and animals give out water vapour
 - (IV) The two processes evaporation and condensation take place continuously in a cycle.


Who is/are correct?

(A) I only


(B) II only


(C) I, II and IV

- (D) All the above statements are correct
- 6. Which of the following is NOT true regarding the care of teeth?
 - (A) Teeth get damaged by chewing food.
 - (B) We should not eat too many sweets.
 - (C) We should brush our teeth twice a day.
 - (D) We should eat fruits and vegetables.
- 7. A man suffered from constipation. The doctor advised him to have lots of roughage and water. Which of these food groups should he take as per the doctor's advice?

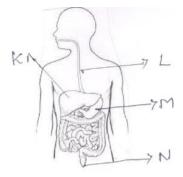




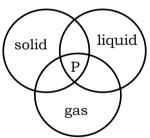




8. The diagram shows the human digestive system. Which of the following is a sac like organ where food is broken down further?



- (A) K
- (B) L
- (C) M
- (D) N
- 9. Sumita found some insects on her clothes that were kept in a cupboard for six months. What should she do to keep insects away from the clothes?
 - (A) Keep moth balls with clothes
- (B) Keep dried Neem leaves with clothes
- (C) Keep silver fish with clothes
- (D) Both (A) and (B)
- 10. Which of the following is NOT a type of tooth?
 - (A) Crown
- (B) Incisor
- (C) Canine
- (D) Molar
- 11. Which of the following can be placed at 'P' in the Venn diagram given below?

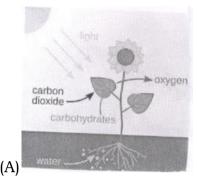


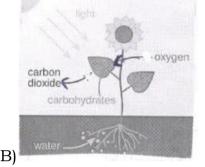
- (A) Water
- (B) Oxygen
- (C) Clay
- (D) Paper
- 12. Read the sentences carefully and choose the correct option:
 - (A) Salt is an insoluble substance
- (B) Sand is a soluble substance.
- (C) In a solution, soluble substances can be separated by filtration
- (D) Solute and solvent together forms a solution
- 13. Who needs to take more carbohydrates?
 - (A) Doctor
- (B) Teacher
- (C) Rickshaw
- (D) Car driver

(A) Condensation (C) Freezing (D) Melting 15. Pinky's father brought a big aquarium for their home. He wanted some real plants to grow inside the aquarium, so that the fish can get oxygen to breathe naturally. Which of these plants should be kept inside the aquarium? (A) Tape grass and pondweed (B) Lotus and water lily (C) Duckweed and water hyacinth (D) All the above 16. Match the following and identify the correct answer A B (1) Incisors (a) Crushing and chewing the food (2) Canines (b) Cutting and biting the food (3) Premolars (c) Chewing and grinding the food (4) Molars (d) Tearing the food (A) 1→b, 2→a, 3→d, 4→c (B) 1→c, 2→b, 3→a, 4→d (C) 1→b, 2→d, 3→a, 4→c (D) 1→d, 2→c, 3→b, 4→a 17. The function of the excretory system correlates to which of the following closely? (A) Evaporation (B) Filtration (C) Condensation (D) Soil erosion 18. In the science lab, samples of solutions containing rice water, salt water, sugar water are given upon adding Iodine. One sample turned bluish black. Which is the one that turned bluish black? (A) Rice water (B) Sugar water (C) Salt water (D) Iodine 19. How is a zoo different from a forest? (i) It is a natural habitat (iii) Animals are fed and taken care by the authorities (iv) Animals are wild	14.	I hung my wet towel outside to dry in the sun. Name the process involved in drying				
15. Pinky's father brought a big aquarium for their home. He wanted some real plants to grow inside the aquarium, so that the fish can get oxygen to breathe naturally. Which of these plants should be kept inside the aquarium? (A) Tape grass and pondweed (B) Lotus and water lily (C) Duckweed and water hyacinth (D) All the above 16. Match the following and identify the correct answer A B (1) Incisors (a) Crushing and chewing the food (2) Canines (b) Cutting and biting the food (3) Premolars (c) Chewing and grinding the food (4) Molars (d) Tearing the food (A) 1→b, 2→a, 3→d, 4→c (B) 1→c, 2→b, 3→a, 4→d (C) 1→b, 2→d, 3→a, 4→c (D) 1→d, 2→c, 3→b, 4→a 17. The function of the excretory system correlates to which of the following closely? (A) Evaporation (B) Filtration (C) Condensation (D) Soil erosion 18. In the science lab, samples of solutions containing rice water, salt water, sugar water are given upon adding Iodine. One sample turned bluish black. Which is the one that turned bluish black? (A) Rice water (B) Sugar water (C) Salt water (D) Iodine 19. How is a zoo different from a forest? (i) It is an artural habitat (ii) It is an artificial habitat (iii) Animals are fed and taken care by the authorities		(A) Condensation	(B) Evaporation			
plants to grow inside the aquarium, so that the fish can get oxygen to breathe naturally. Which of these plants should be kept inside the aquarium? (A) Tape grass and pondweed (B) Lotus and water lily (C) Duckweed and water hyacinth (D) All the above 16. Match the following and identify the correct answer A B (1) Incisors (a) Crushing and chewing the food (2) Canines (b) Cutting and biting the food (3) Premolars (c) Chewing and grinding the food (4) Molars (d) Tearing the food (A) 1→b, 2→a, 3→d, 4→c (B) 1→c, 2→b, 3→a, 4→d (C) 1→b, 2→d, 3→a, 4→c (D) 1→d, 2→c, 3→b, 4→a 17. The function of the excretory system correlates to which of the following closely? (A) Evaporation (B) Filtration (C) Condensation (D) Soil erosion 18. In the science lab, samples of solutions containing rice water, salt water, sugar water are given upon adding Iodine. One sample turned bluish black. Which is the one that turned bluish black? (A) Rice water (B) Sugar water (C) Salt water (D) Iodine 19. How is a zoo different from a forest? (i) It is an atural habitat (ii) Animals are fed and taken care by the authorities		(C) Freezing	(D) Melting			
naturally. Which of these plants should be kept inside the aquarium? (A) Tape grass and pondweed (B) Lotus and water lily (C) Duckweed and water hyacinth (D) All the above 16. Match the following and identify the correct answer A B (1) Incisors (a) Crushing and chewing the food (2) Canines (b) Cutting and biting the food (3) Premolars (c) Chewing and grinding the food (4) Molars (4) Molars (6) Tearing the food (7) Tearing the food (8) Tearing the food (9) Tearing the food (10) Tearing the food (11) Tearing the food (12) Tearing the food (13) Tearing the food (14) Tearing the food (15) Tearing the food (16) Tearing the food (17) Tearing the food (18) Tearing the food (19) Tearing the food (19) Tearing the food (10) Tearing the food (10	15.	, , , , , , , , , , , , , , , , , , , ,				
(A) Tape grass and pondweed (C) Duckweed and water hyacinth (D) All the above 16. Match the following and identify the correct answer A B (1) Incisors (a) Crushing and chewing the food (2) Canines (b) Cutting and biting the food (3) Premolars (c) Chewing and grinding the food (4) Molars (d) Tearing the food (A) 1→b, 2→a, 3→d, 4→c (B) 1→c, 2→b, 3→a, 4→d (C) 1→b, 2→d, 3→a, 4→c (D) 1→d, 2→c, 3→b, 4→a 17. The function of the excretory system correlates to which of the following closely? (A) Evaporation (B) Filtration (C) Condensation (B) Filtration (C) Condensation (D) Soil erosion 18. In the science lab, samples of solutions containing rice water, salt water, sugar water are given upon adding Iodine. One sample turned bluish black. Which is the one that turned bluish black? (A) Rice water (B) Sugar water (C) Salt water (D) Iodine 19. How is a zoo different from a forest? (i) It is a natural habitat (iii) Animals are fed and taken care by the authorities						
A B (1) Incisors (a) Crushing and chewing the food (2) Canines (b) Cutting and biting the food (3) Premolars (c) Chewing and grinding the food (4) Molars (d) Tearing the food (A) 1→b, 2→a, 3→d, 4→c (B) 1→c, 2→b, 3→a, 4→d (C) 1→b, 2→d, 3→a, 4→c (D) 1→d, 2→c, 3→b, 4→a 17. The function of the excretory system correlates to which of the following closely? (A) Evaporation (B) Filtration (C) Condensation (D) Soil erosion 18. In the science lab, samples of solutions containing rice water, salt water, sugar water are given upon adding Iodine. One sample turned bluish black. Which is the one that turned bluish black? (A) Rice water (B) Sugar water (C) Salt water (D) Iodine 19. How is a zoo different from a forest? (i) It is a natural habitat (iii) Animals are fed and taken care by the authorities		_				
(1) Incisors (a) Crushing and chewing the food (2) Canines (b) Cutting and biting the food (3) Premolars (c) Chewing and grinding the food (4) Molars (d) Tearing the food (A) 1→b, 2→a, 3→d, 4→c (B) 1→c, 2→b, 3→a, 4→d (C) 1→b, 2→d, 3→a, 4→c (D) 1→d, 2→c, 3→b, 4→a 17. The function of the excretory system correlates to which of the following closely? (A) Evaporation (B) Filtration (C) Condensation (D) Soil erosion 18. In the science lab, samples of solutions containing rice water, salt water, sugar water are given upon adding Iodine. One sample turned bluish black. Which is the one that turned bluish black? (A) Rice water (B) Sugar water (C) Salt water (D) Iodine 19. How is a zoo different from a forest? (i) It is a natural habitat (iii) Animals are fed and taken care by the authorities		(C) Duckweed and water hyacinth	(D) All the above			
(1) Incisors (a) Crushing and chewing the food (2) Canines (b) Cutting and biting the food (3) Premolars (c) Chewing and grinding the food (4) Molars (d) Tearing the food (A) 1→b, 2→a, 3→d, 4→c (B) 1→c, 2→b, 3→a, 4→d (C) 1→b, 2→d, 3→a, 4→c (D) 1→d, 2→c, 3→b, 4→a 17. The function of the excretory system correlates to which of the following closely? (A) Evaporation (B) Filtration (C) Condensation (D) Soil erosion 18. In the science lab, samples of solutions containing rice water, salt water, sugar water are given upon adding Iodine. One sample turned bluish black. Which is the one that turned bluish black? (A) Rice water (B) Sugar water (C) Salt water (D) Iodine 19. How is a zoo different from a forest? (i) It is a natural habitat (ii) Animals are fed and taken care by the authorities	16.	Match the following and identify the	e correct answer			
 (2) Canines (b) Cutting and biting the food (3) Premolars (c) Chewing and grinding the food (4) Molars (d) Tearing the food (A) 1→b, 2→a, 3→d, 4→c (B) 1→c, 2→b, 3→a, 4→d (C) 1→b, 2→d, 3→a, 4→c (D) 1→d, 2→c, 3→b, 4→a 17. The function of the excretory system correlates to which of the following closely? (A) Evaporation (B) Filtration (C) Condensation (D) Soil erosion 18. In the science lab, samples of solutions containing rice water, salt water, sugar water are given upon adding Iodine. One sample turned bluish black. Which is the one that turned bluish black? (A) Rice water (B) Sugar water (C) Salt water (D) Iodine 19. How is a zoo different from a forest? (i) It is an artificial habitat (iii) Animals are fed and taken care by the authorities 		A	В			
(3) Premolars (4) Molars (d) Tearing the food (A) 1→b, 2→a, 3→d, 4→c (B) 1→c, 2→b, 3→a, 4→d (C) 1→b, 2→d, 3→a, 4→c (D) 1→d, 2→c, 3→b, 4→a 17. The function of the excretory system correlates to which of the following closely? (A) Evaporation (B) Filtration (C) Condensation (D) Soil erosion 18. In the science lab, samples of solutions containing rice water, salt water, sugar water are given upon adding Iodine. One sample turned bluish black. Which is the one that turned bluish black? (A) Rice water (B) Sugar water (C) Salt water (D) Iodine 19. How is a zoo different from a forest? (i) It is a natural habitat (ii) Animals are fed and taken care by the authorities		(1) Incisors	(a) Crushing and chewing the food			
 (4) Molars (d) Tearing the food (A) 1→b, 2→a, 3→d, 4→c (B) 1→c, 2→b, 3→a, 4→d (C) 1→b, 2→d, 3→a, 4→c (D) 1→d, 2→c, 3→b, 4→a 17. The function of the excretory system correlates to which of the following closely? (A) Evaporation (B) Filtration (C) Condensation (D) Soil erosion 18. In the science lab, samples of solutions containing rice water, salt water, sugar water are given upon adding Iodine. One sample turned bluish black. Which is the one that turned bluish black? (A) Rice water (B) Sugar water (C) Salt water (D) Iodine 19. How is a zoo different from a forest? (i) It is a natural habitat (ii) It is an artificial habitat (iii) Animals are fed and taken care by the authorities 		(2) Canines	(b) Cutting and biting the food			
 (A) 1→b, 2→a, 3→d, 4→c (B) 1→c, 2→b, 3→a, 4→d (C) 1→b, 2→d, 3→a, 4→c (D) 1→d, 2→c, 3→b, 4→a 17. The function of the excretory system correlates to which of the following closely? (A) Evaporation (B) Filtration (C) Condensation (D) Soil erosion 18. In the science lab, samples of solutions containing rice water, salt water, sugar water are given upon adding Iodine. One sample turned bluish black. Which is the one that turned bluish black? (A) Rice water (B) Sugar water (C) Salt water (D) Iodine 19. How is a zoo different from a forest? (i) It is a natural habitat (ii) It is an artificial habitat (iii) Animals are fed and taken care by the authorities 		(3) Premolars	(c) Chewing and grinding the food			
 (C) 1→b, 2→d, 3→a, 4→c (D) 1→d, 2→c, 3→b, 4→a 17. The function of the excretory system correlates to which of the following closely? (A) Evaporation (B) Filtration (C) Condensation (D) Soil erosion 18. In the science lab, samples of solutions containing rice water, salt water, sugar water are given upon adding Iodine. One sample turned bluish black. Which is the one that turned bluish black? (A) Rice water (B) Sugar water (C) Salt water (D) Iodine 19. How is a zoo different from a forest? (i) It is a natural habitat (ii) It is an artificial habitat (iii) Animals are fed and taken care by the authorities 		(4) Molars	(d) Tearing the food			
17. The function of the excretory system correlates to which of the following closely? (A) Evaporation (C) Condensation (D) Soil erosion 18. In the science lab, samples of solutions containing rice water, salt water, sugar water are given upon adding Iodine. One sample turned bluish black. Which is the one that turned bluish black? (A) Rice water (B) Sugar water (C) Salt water (D) Iodine 19. How is a zoo different from a forest? (i) It is a natural habitat (iii) Animals are fed and taken care by the authorities		(A) $1\rightarrow$ b, $2\rightarrow$ a, $3\rightarrow$ d, $4\rightarrow$ c	(B) $1\rightarrow c$, $2\rightarrow b$, $3\rightarrow a$, $4\rightarrow d$			
closely? (A) Evaporation (C) Condensation (D) Soil erosion 18. In the science lab, samples of solutions containing rice water, salt water, sugar water are given upon adding Iodine. One sample turned bluish black. Which is the one that turned bluish black? (A) Rice water (B) Sugar water (C) Salt water (D) Iodine 19. How is a zoo different from a forest? (i) It is a natural habitat (iii) Animals are fed and taken care by the authorities		(C) $1\rightarrow b$, $2\rightarrow d$, $3\rightarrow a$, $4\rightarrow c$	(D) $1\rightarrow d$, $2\rightarrow c$, $3\rightarrow b$, $4\rightarrow a$			
(C) Condensation (D) Soil erosion 18. In the science lab, samples of solutions containing rice water, salt water, sugar water are given upon adding Iodine. One sample turned bluish black. Which is the one that turned bluish black? (A) Rice water (B) Sugar water (C) Salt water (D) Iodine 19. How is a zoo different from a forest? (i) It is a natural habitat (ii) It is an artificial habitat (iii) Animals are fed and taken care by the authorities	17.		n correlates to which of the following			
 18. In the science lab, samples of solutions containing rice water, salt water, sugar water are given upon adding Iodine. One sample turned bluish black. Which is the one that turned bluish black? (A) Rice water (B) Sugar water (C) Salt water (D) Iodine 19. How is a zoo different from a forest? (i) It is a natural habitat (ii) It is an artificial habitat (iii) Animals are fed and taken care by the authorities 		(A) Evaporation	(B) Filtration			
water are given upon adding Iodine. One sample turned bluish black. Which is the one that turned bluish black? (A) Rice water (B) Sugar water (C) Salt water (D) Iodine 19. How is a zoo different from a forest? (i) It is a natural habitat (ii) It is an artificial habitat (iii) Animals are fed and taken care by the authorities		(C) Condensation	(D) Soil erosion			
(C) Salt water (D) Iodine 19. How is a zoo different from a forest? (i) It is a natural habitat (ii) It is an artificial habitat (iii) Animals are fed and taken care by the authorities	18.	water are given upon adding Iodine				
19. How is a zoo different from a forest?(i) It is a natural habitat (ii) It is an artificial habitat (iii) Animals are fed and taken care by the authorities		(A) Rice water	(B) Sugar water			
(i) It is a natural habitat (ii) It is an artificial habitat (iii) Animals are fed and taken care by the authorities		(C) Salt water	(D) Iodine			
(iii) Animals are fed and taken care by the authorities	19.	How is a zoo different from a forest	?			
·		(i) It is a natural habitat (ii) It is an artificial habitat				
(iv) Animals are wild		(iii) Animals are fed and taken care by the authorities				
		(iv) Animals are wild				
(A) (i) and (iv) (B) (ii) and (iii) (C) (i) and (iii) (D) (iii) and (iv)		(A) (i) and (iv) (B) (ii) and (iii)	(C) (i) and (iii) (D) (iii) and (iv)			

- 20. Though aquatic, unlike shark, why do whales and dolphins, come to the surface?
 - (A) They breathe the atmospheric oxygen
 - (B) They breathe dissolved oxygen
 - (C) They find a mate

- (D) They lay eggs
- 21. Among the following, which picture is describing the process of photosynthesis correctly?





(C) A and B correct

- (D) A and B wrong.
- 22. Which of the following involves change of matter from liquid to solid?
 - (A) Curdling of milk

(B) Burning bricks in a kiln

(C) Boiling of water

- (D) Blowing air into a balloon
- 23. Tara says 'Glucose is prepared food'

Dora says 'Starch is a stored food'

Whose statement is correct?

(A) Only Tara's

(B) Only Dora's

(C) Both are correct

- (D)Both are wrong
- 24. Look at the picture and answer the following: Name the fluid the nurse is taking for testing.



- (A) Blood
- (B) Urine
- (C) Water
- (D) None of these

25. Which of the following is incorrect?

	Nutrient	Example
(A)	Carbohydrates	Fish
(B)	Proteins	Milk
(C)	Vitamins	Fruits and vegetables
(D)	Fats	Ghee and butter

26. The diagram below shows the stomata found on the underside of a leaf. Which of the following parts in the human body performs a function similar to that performed by the stomata?



- (A) Veins
- (B) Lungs
- (C) Stomata
- (D) Intestines
- 27. In what form does the potato plant store its extra food?
 - (A) Protein
- (B) Glucose
- (C) Vitamin
- (D) Starch
- 28. Look at the picture carefully. Why does it have leaves in the shape of a container?



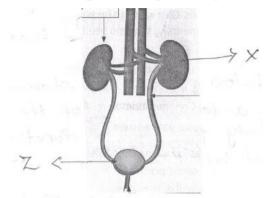
(A) To take oxygen

(B) To trap insects

(C) To protect itself

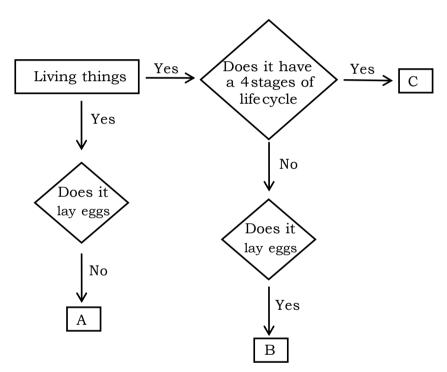
(D)None of these

29. Label the given diagram, by choosing the correct option



- (A) X Kidneys, Z Urethra
- (C) X Kidneys, Z Ureters
- (B) X Bladder, Z Ureters
- (D) X Kidneys, Z Bladder

30.



Study the above flow chart and choose the correct option.


- (A) A Human, B Hen, C Butterfly
- (B) A Frog, B Hen, C Human
- (C) A Hen, B Frog, C Butterfly
- (D) A Butterfly, B Human, C Hen
- 31. Who was the first man to step on the Moon?
 - (A) Neil Armstrong

(B)Rakesh Sharma

(C) Yuri Gagarin

(D)Kalpanachawla

32. Observe the given figure, carefully. What does it show?



1	(A)	Sea	breeze
И	4 1	, DCa	DICE

(B) Land breeze

(C) Mountain breeze

(D) All the above

33. If a table is moved across the room,	is said to be done
--	--------------------

(A) Force

(B) Energy

(C) Work

(D) Pull

34. _____ is the hottest planet of the solar system.

(A) Earth

(B) Mercury

(C) Neptune

(D) Venus

35. Four children grouped some plants, based on their habitats like areas of plain, heavy rain falls, mountains and deserts.

Karthik

: Neem, Peepal

Jyothi

: Pine, Fir

Zoya

: Rubber tree, teak tree

Hanik

: Coconut and babool

Who has grouped plants incorrectly?

(A)Karthik

(B)Jyothi

(C)Zoya

(D)Hanik

36. Class IV students were asked to make a list of some material fibres, but by mistake, they also listed some synthetic fibres. Remove the synthetic fibres from the given list of fibres.

Cotton, Nylon, Silk, polyester, wool, jute

(A) Nylon and polyester

(B) Nylon and polyester

(C) Wool and polyester

(D) Silk and jute.

- 37. Read the statements carefully and choose the correct option.
 - Statement A: Albumen contains rich proteins
 - Statement B: Egg yolk is rich in fats and proteins.
 - (A) Statement A is correct B is wrong.
 - (B) Statement B is correct A is wrong.
 - (C) Both the statements are correct.
 - (D) Both the statements are wrong.
- 38. Which of the following activities would need energy the most?
 - (A) Riding a bicycle up a hill
- (B) Walking.
- (C) Riding a bicycle on a leveled ground.
- (D) Doing homework.
- 39. Identify the given simple machine



- (A) Pulley
- (B) Lever
- (C) Screw
- (D) Wedge
- 40. Look at the picture. What kind of animals is it?



- (A) Aquatic
- (B) Aves
- (C) Amphibian
- (D) Mammal